Name: _____

Date: _____

Time: ____ : ____ - ____ : ____

Add the objects and write the correct answer.

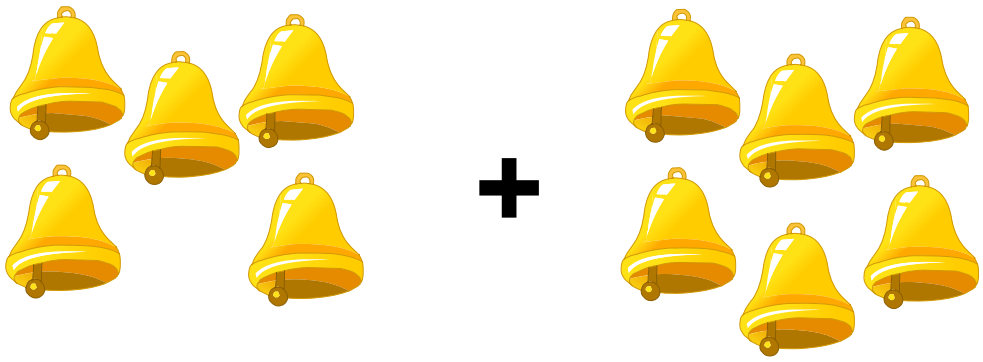

+ =

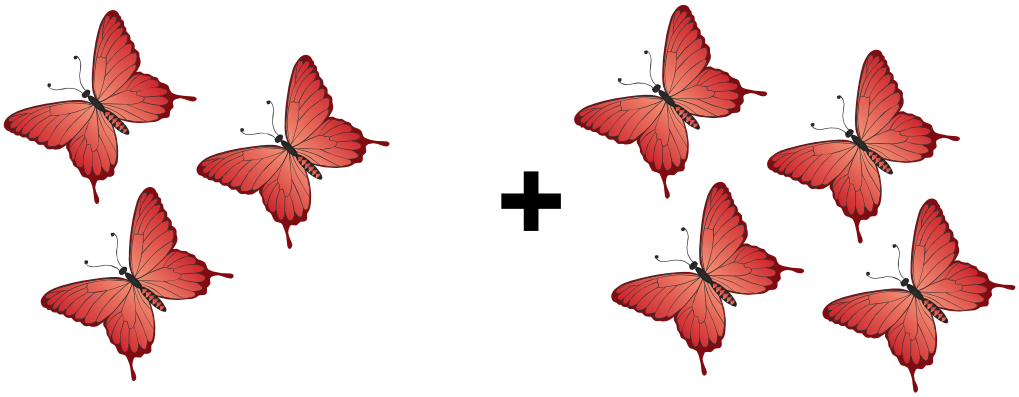

+ =

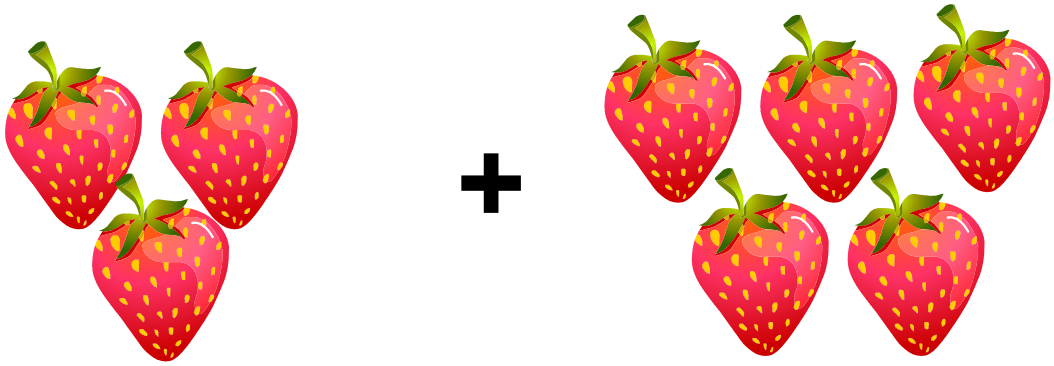

+ =

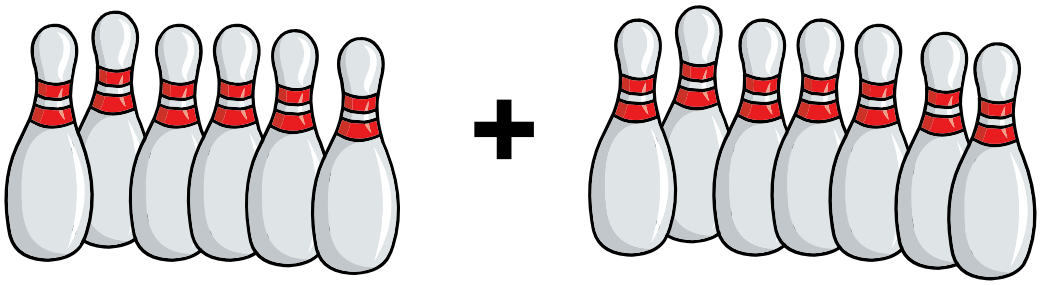

+ =

Copyright © Turtlediary.com. All rights reserved www.turtlediary.com