Name: _____

Date: _____

Time: ____ : ____ - ____ : ____

Write down the fraction that shows what part of each set is colored.

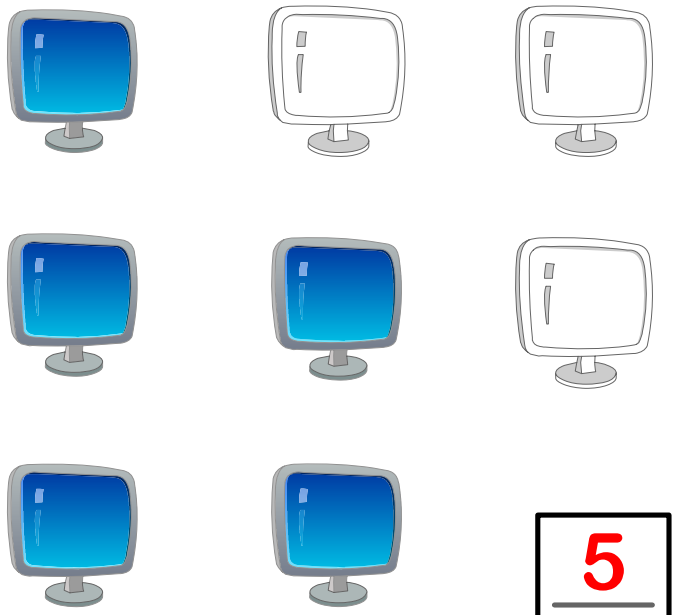

$\frac{5}{8}$

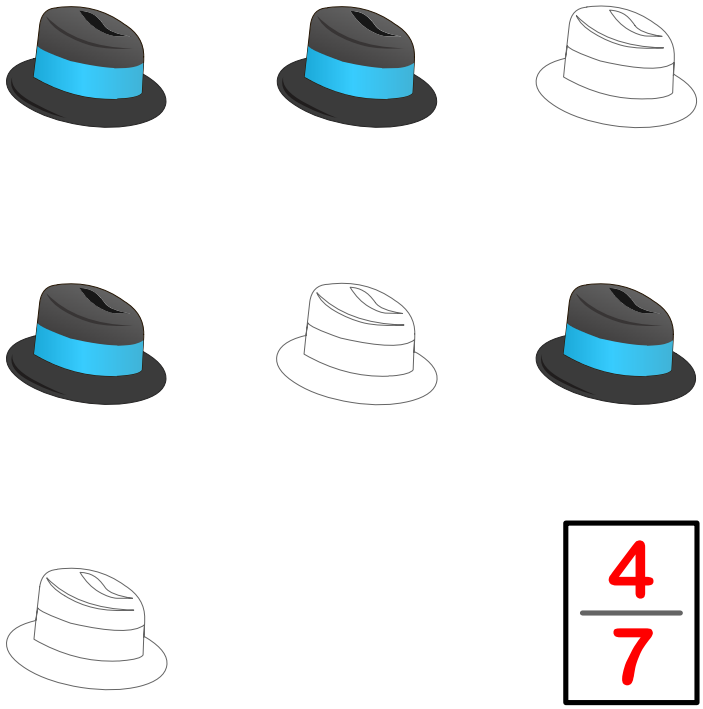

$\frac{4}{7}$

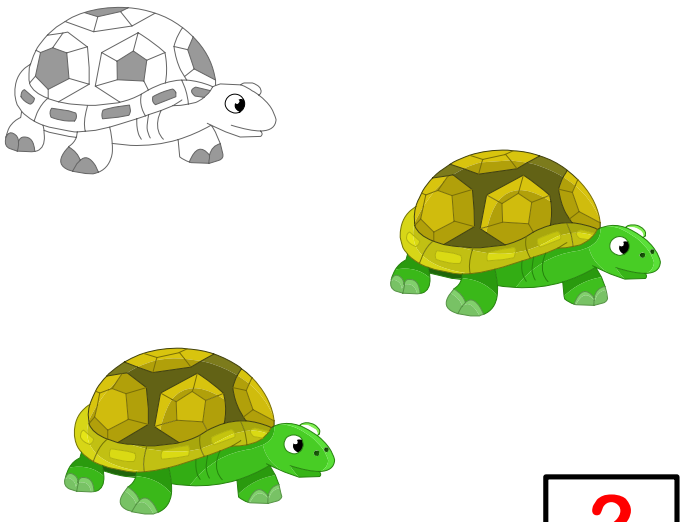

$\frac{2}{3}$

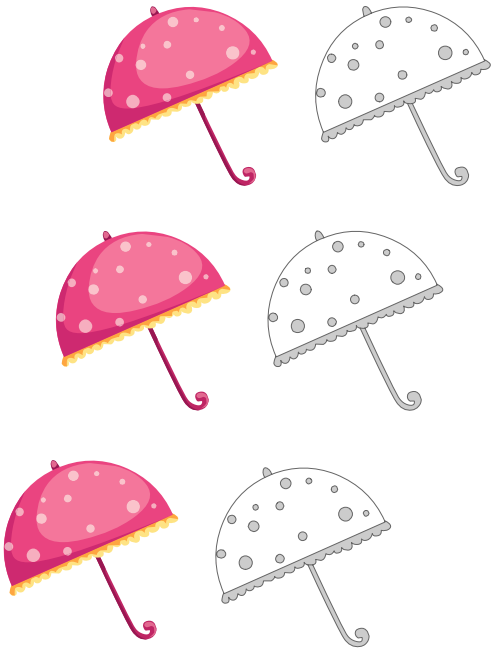

$\frac{3}{6}$

Copyright © Turtlediary.com. All rights reserved www.turtlediary.com