Name: _____

Date: _____

Time: ____ : ____ - ____ : ____

Add the objects and write the correct answer.

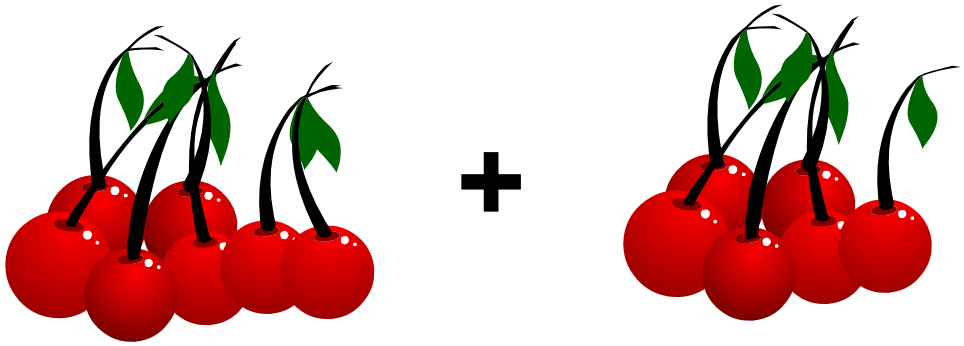

\+ = 13

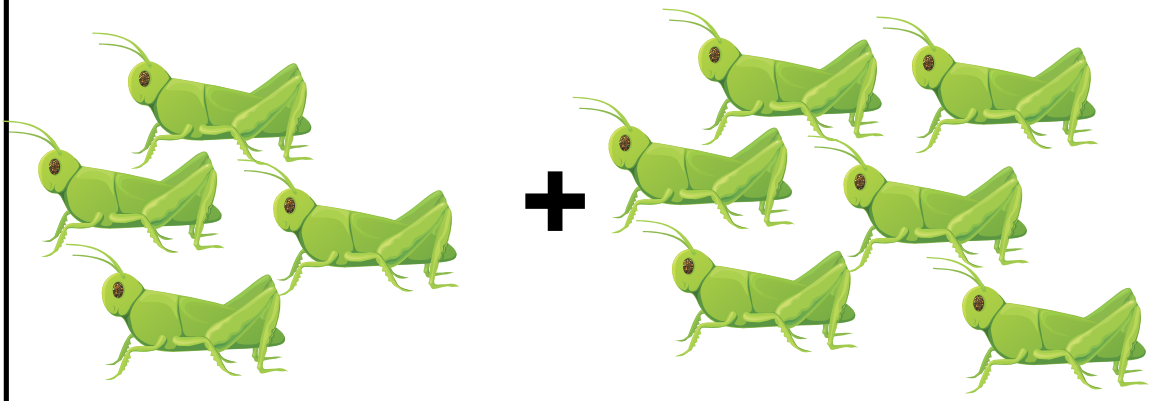

\+ = 10

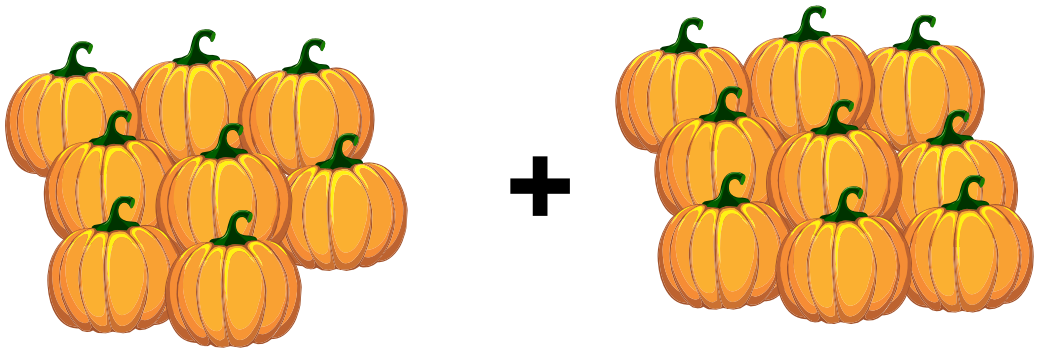

\+ = 17

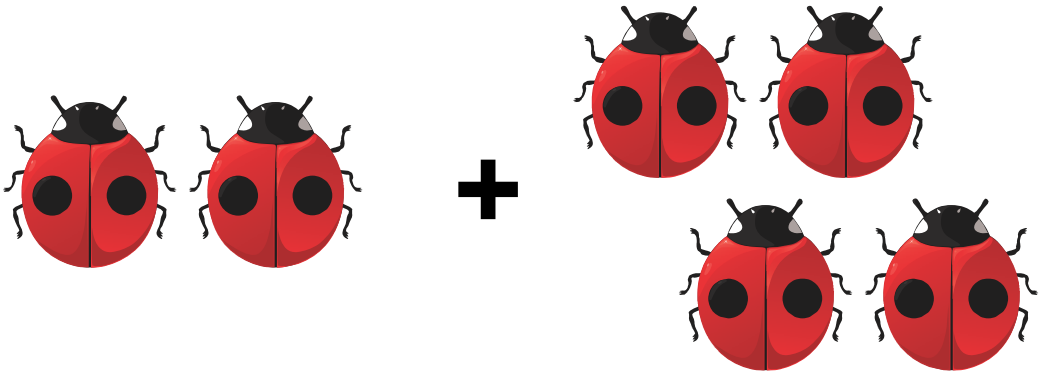

\+ = 6

Copyright © Turtlediary.com. All rights reserved www.turtlediary.com