Name: _____

Date: _____

Time: ____ : ____ - ____ : ____

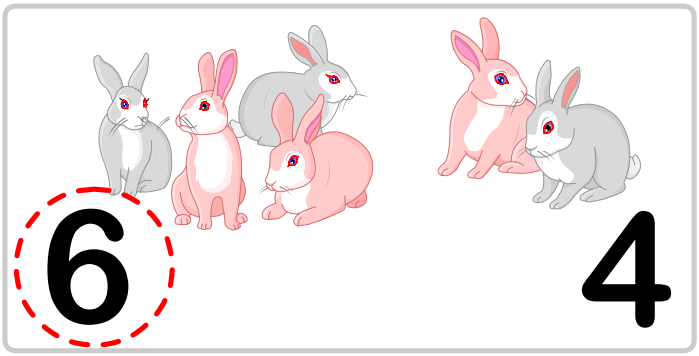

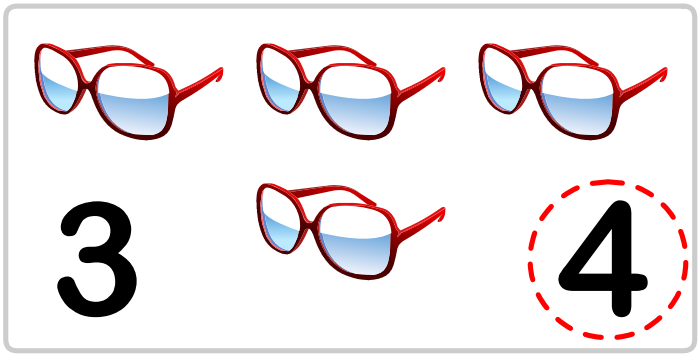

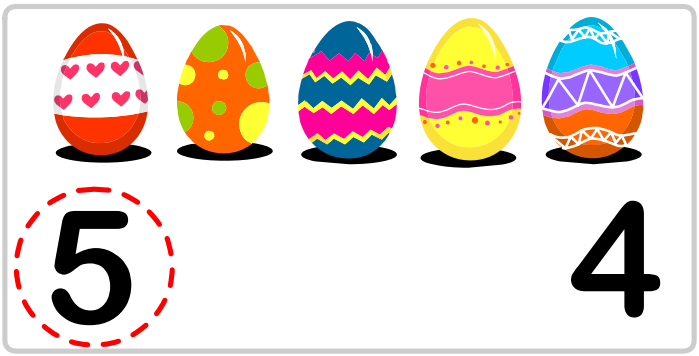

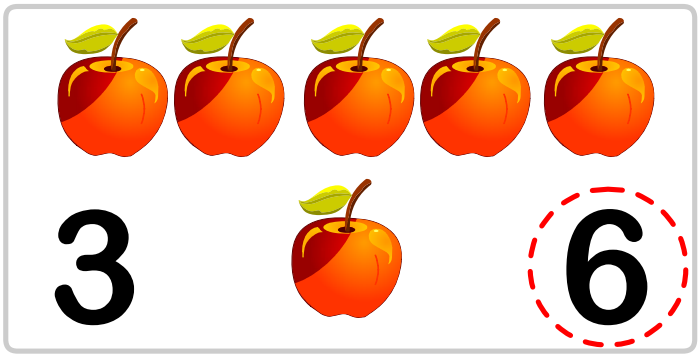

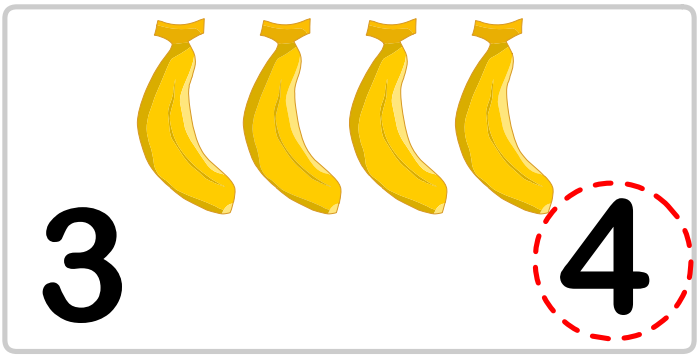

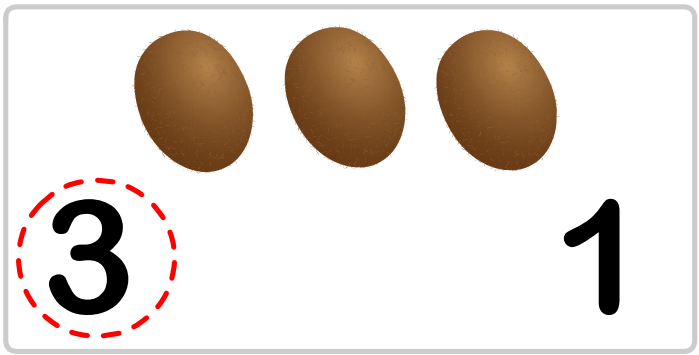

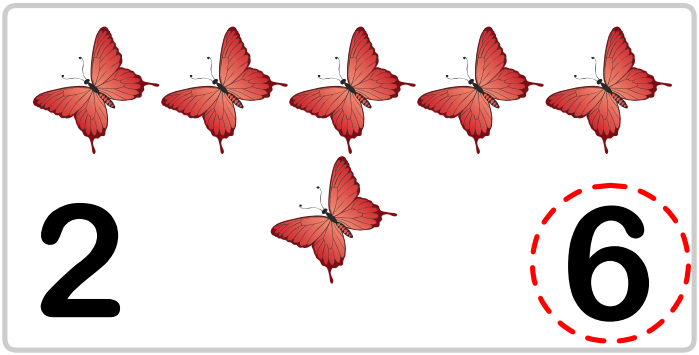

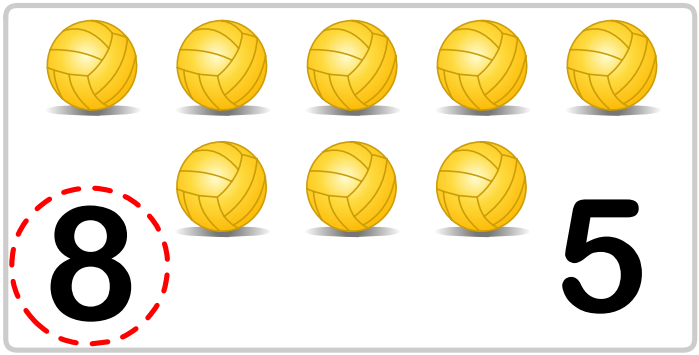

Count the pictures and circle the correct number.

Copyright © Turtlediary.com. All rights reserved www.turtlediary.com